Nome: _____ Data: __/__/____

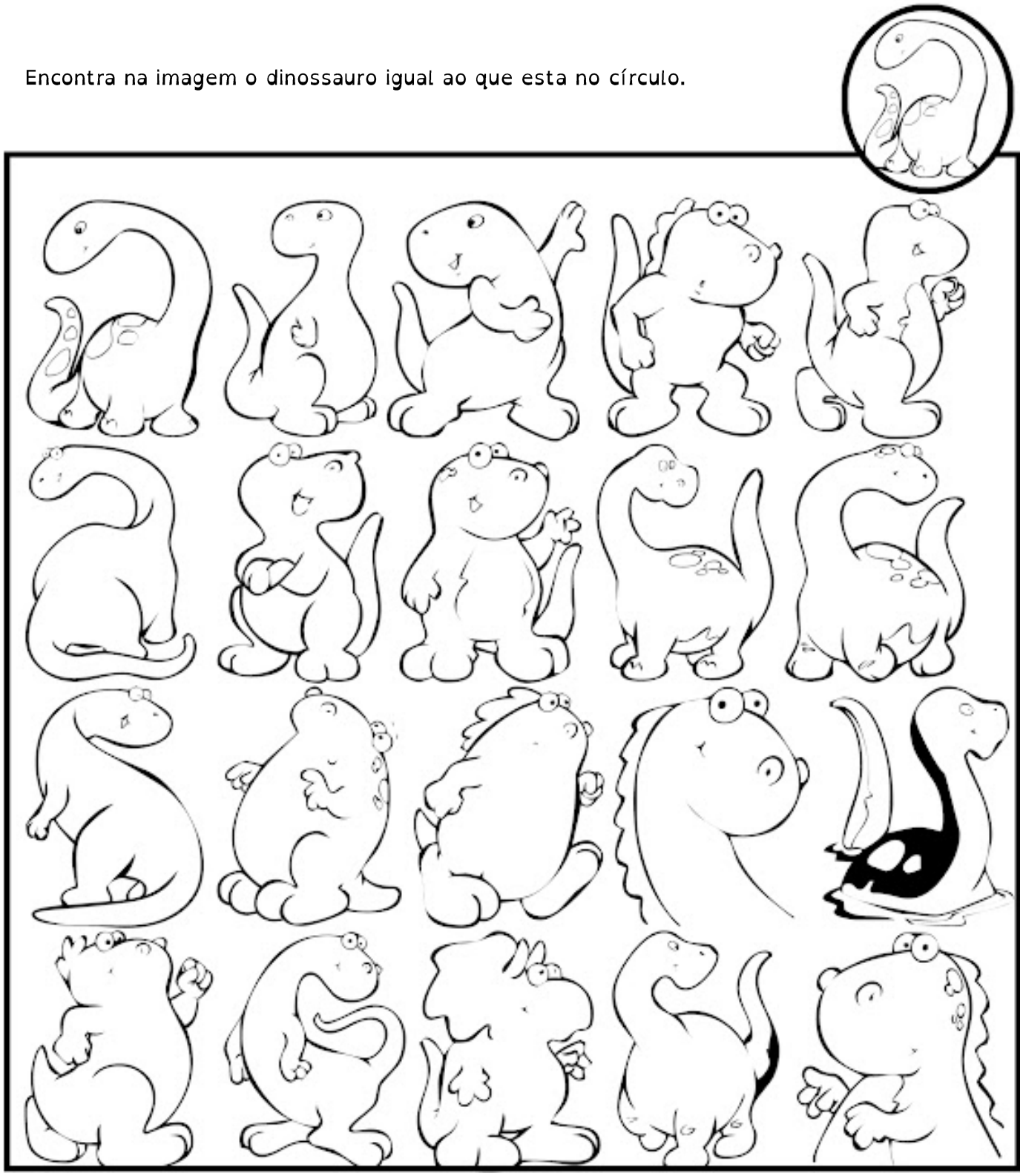

Encontra na imagem o dinossauro igual ao que esta no círculo.

REFERENCIAL DE BOAS PRÁTICAS-

Nome: _____ Data: __/__/____

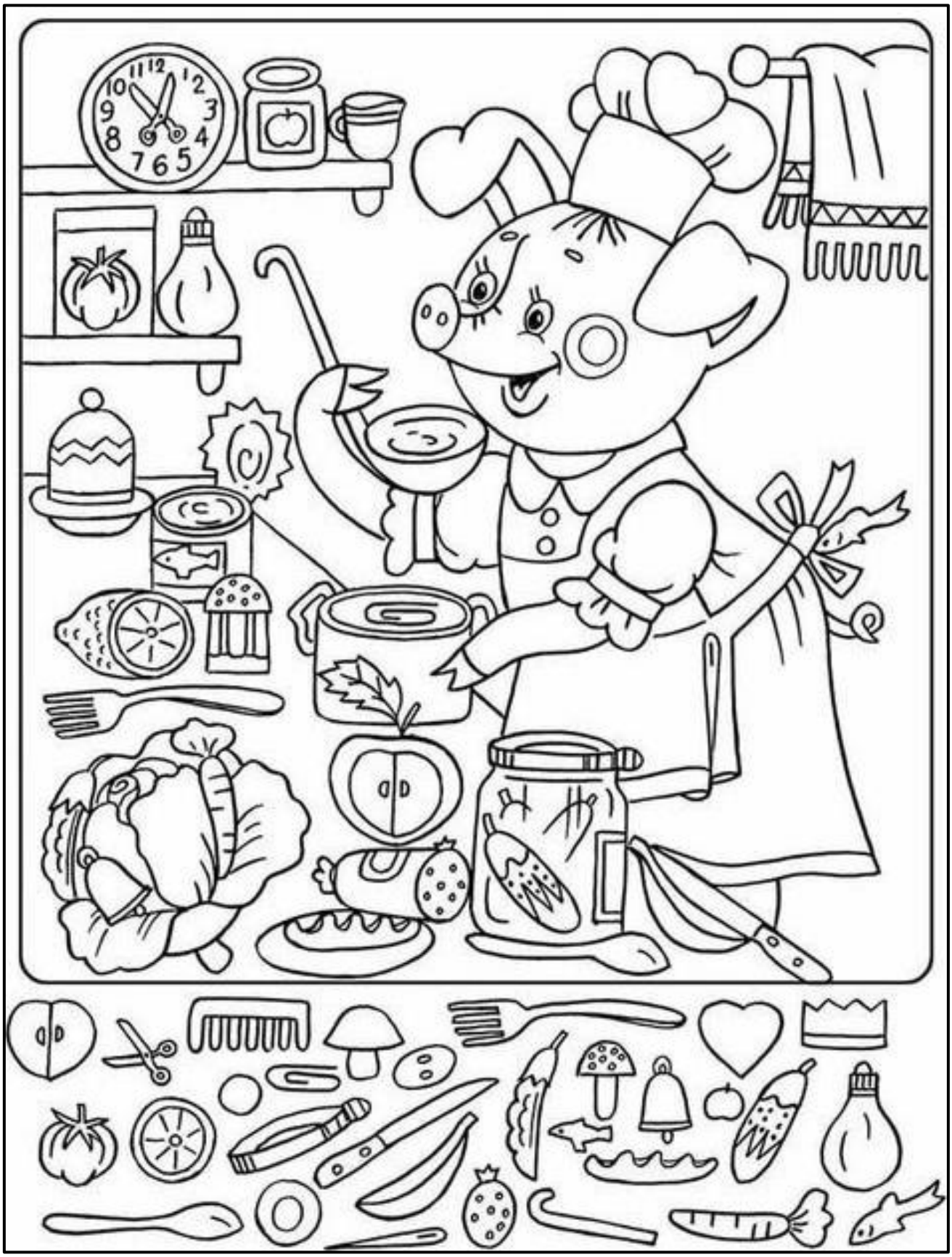

Encontra na imagem em baixo, os objetos indicados no retângulo.

Nome: _____ Data: __/__/____

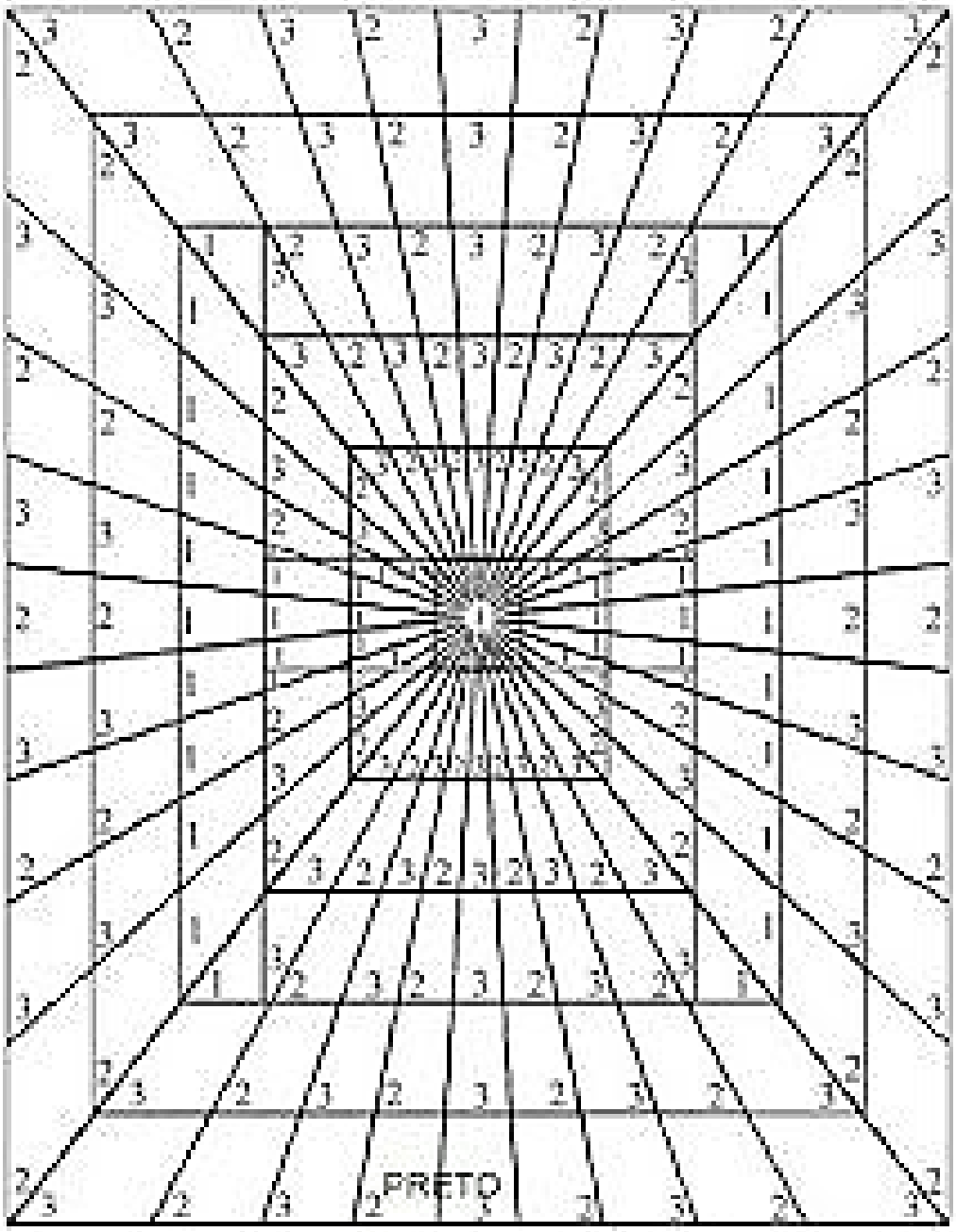

Pinta de acordo com a legenda:

1 = PRETO 2 = AMARELO

3 = VERMELHO

Nome: _____ Data: __/__/____

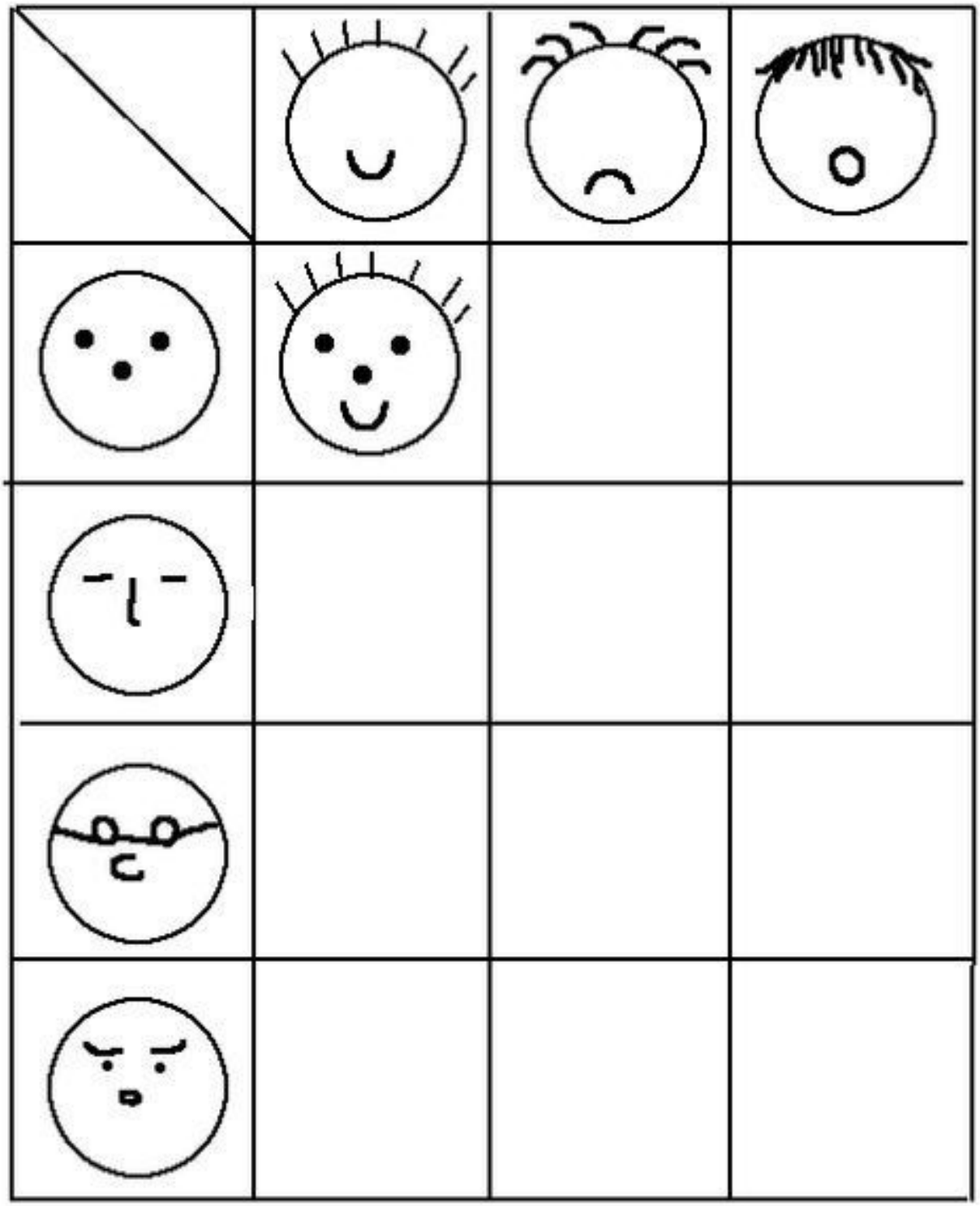

Completa a imagem de acordo com o exemplo apresentado:

Nome: _____ Data: __/__/____

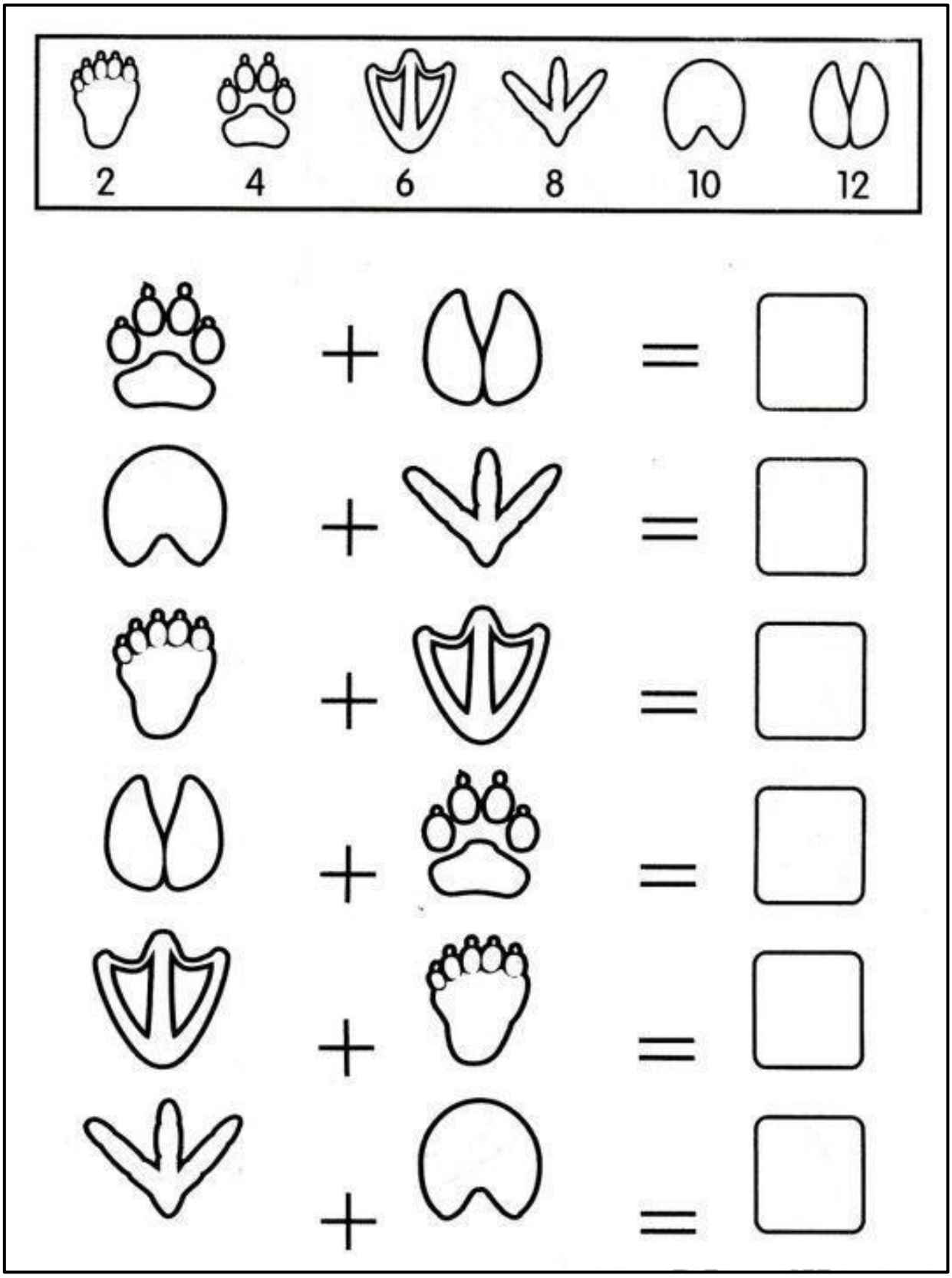

Com o recurso ao retângulo em baixo, realiza o exercício:

REFERENCIAL DE BOAS PRÁTICAS-

Nome: _____ Data: __/__/____

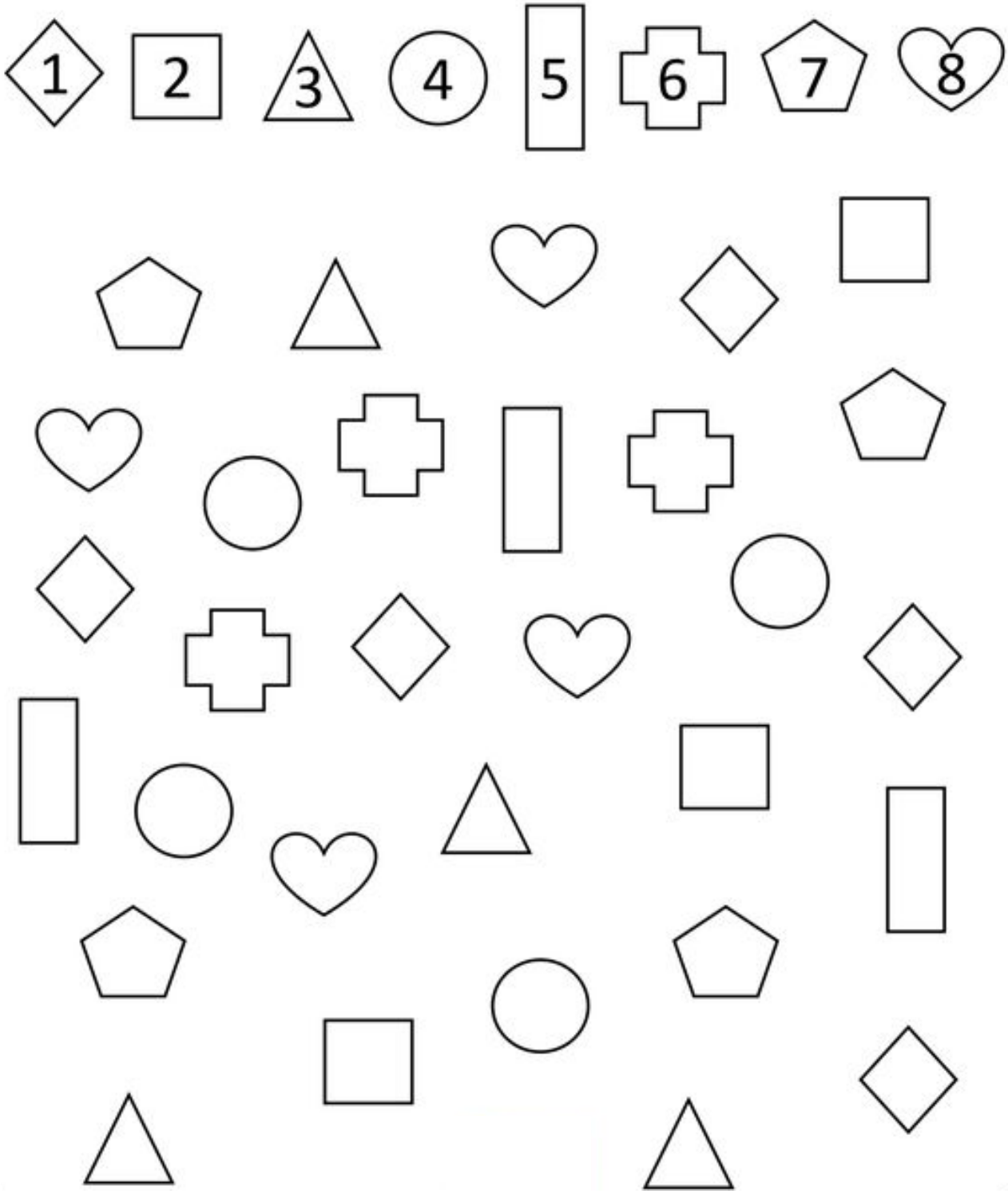

Escreve em cada figura geométrica o número correspondente:

Nome: _____ Data: __/__/____

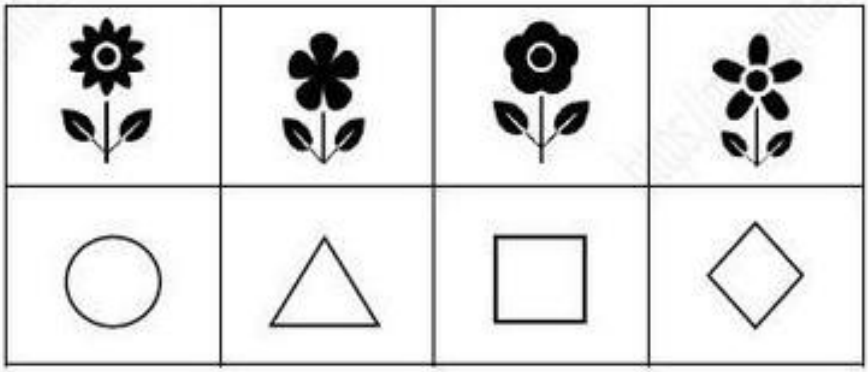

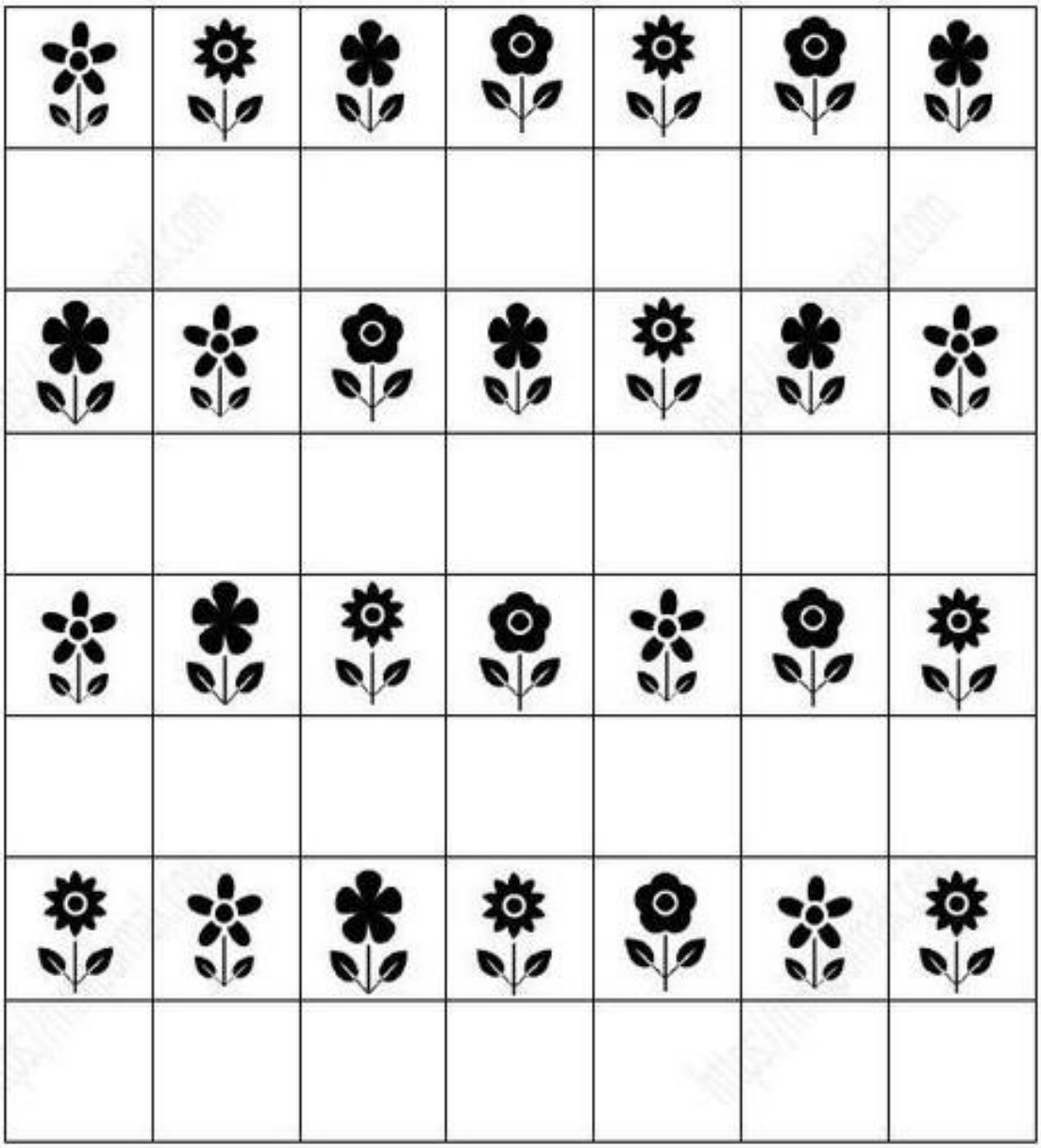

Desenhe em cada quadrado a figura geométrica correspondente, de acordo com a matriz apresentada:

Nome: _____ Data: __/__/____

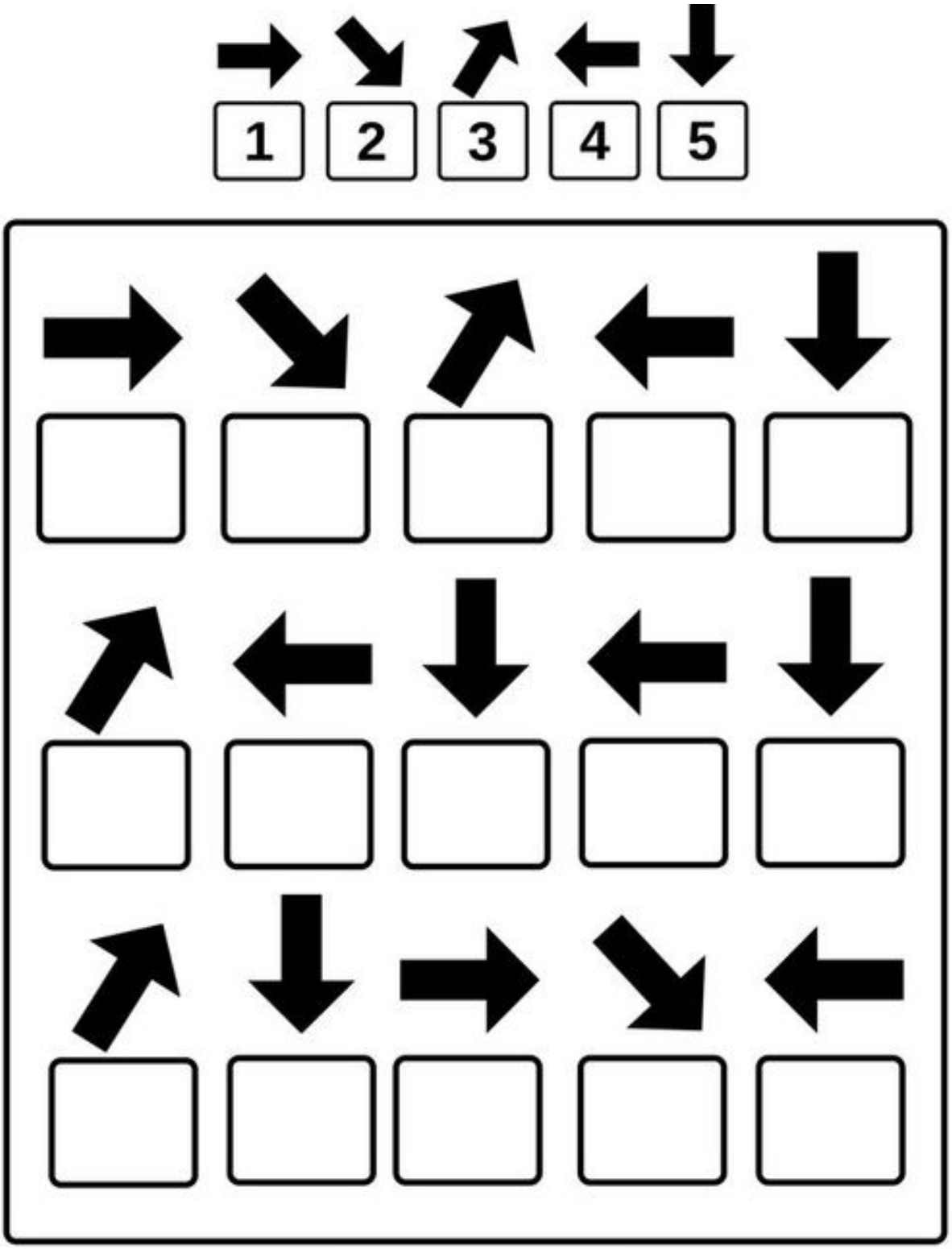

Complete conforme o exemplo:

Nome: _____ Data: __/__/____

Complete conforme o exemplo:

1	2	3	4
○	△	□	×

2	4	4	4	3	1	2	4	1	4

1	4	3	3	1	2	1	3	1	3

1	1	4	2	4	2	1	4	2	1

4	1	2	1	4	1	3	3	3	3

2	2	2	2	3	3	4	3	2	1

REFERENCIAL DE BOAS PRÁTICAS-

Nome: _____ Data: __/__/____

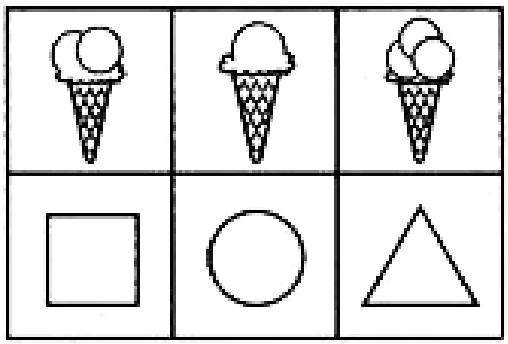

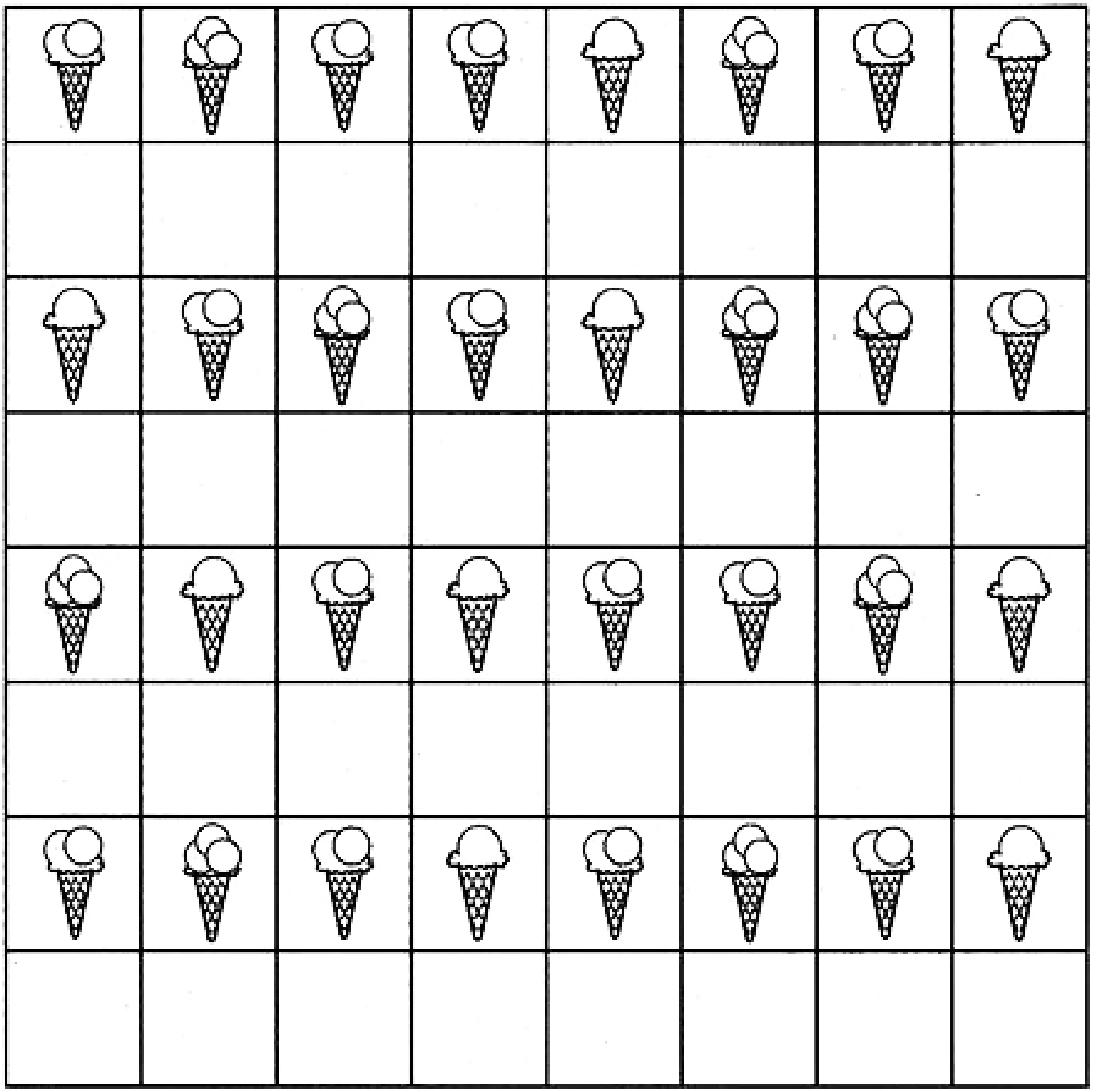

Complete conforme o exemplo:

REFERENCIAL DE BOAS PRÁTICAS-

Nome: _____ Data: __/__/____

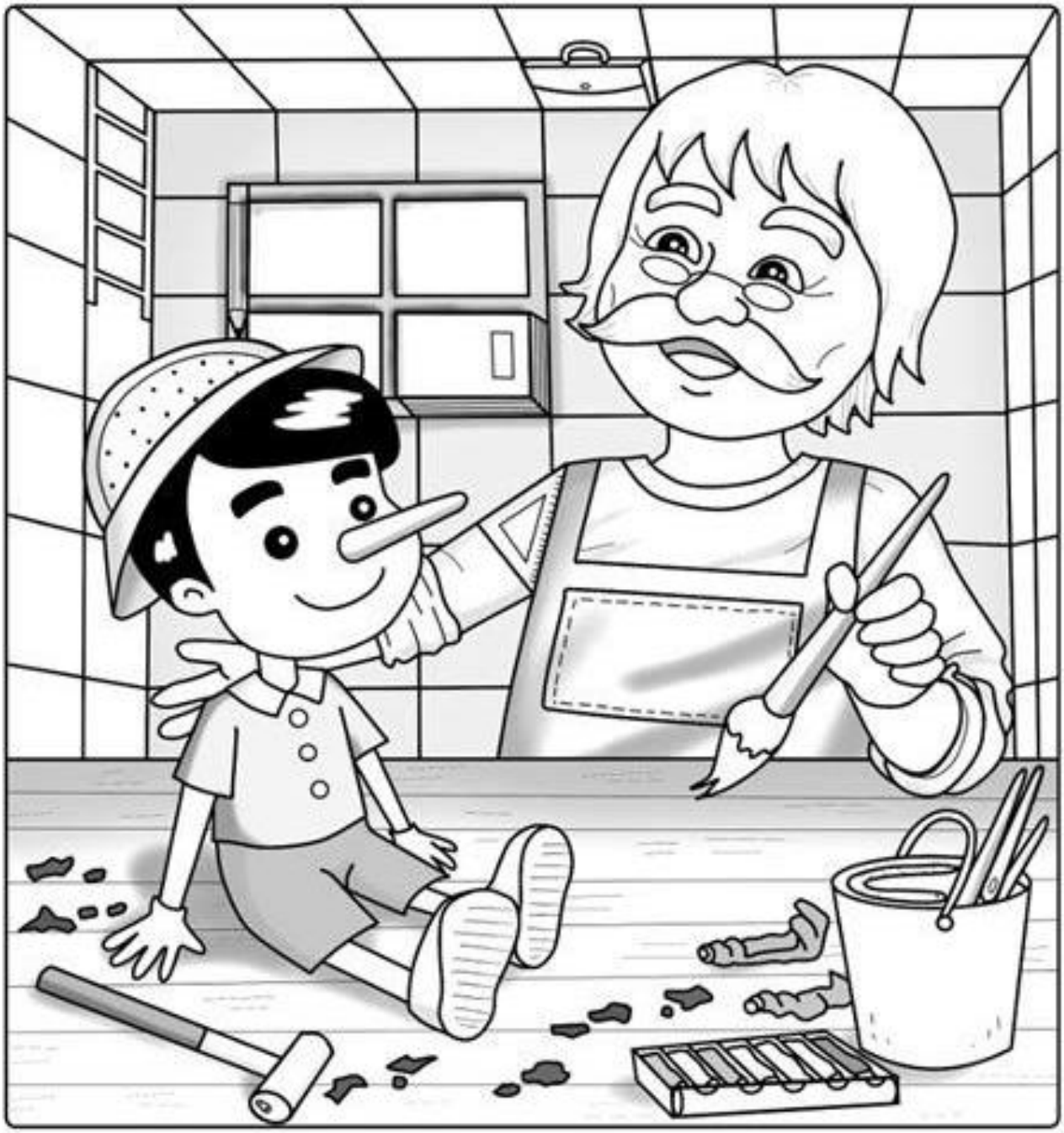

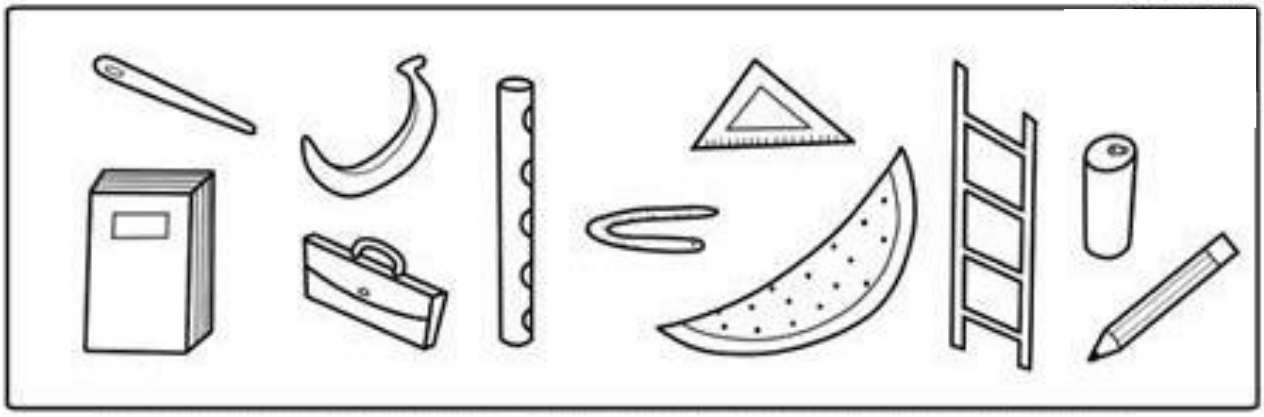

Encontre na imagem os objetos abaixo indicados e pinte-os: